Telling the Time

Write down the time each clock is showing on the line underneath.

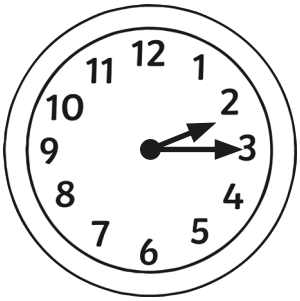

_____

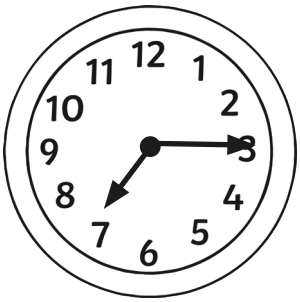

_____

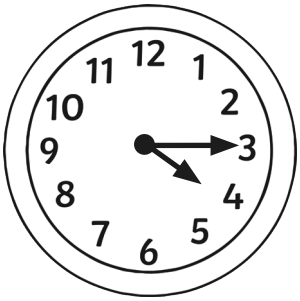

_____

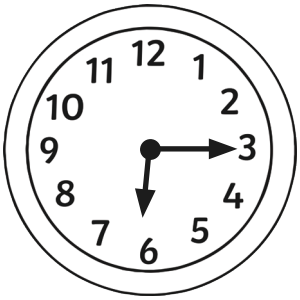

_____

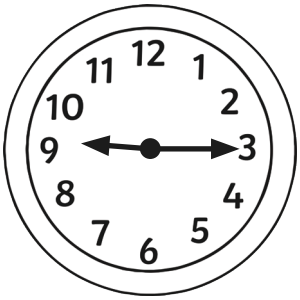

_____

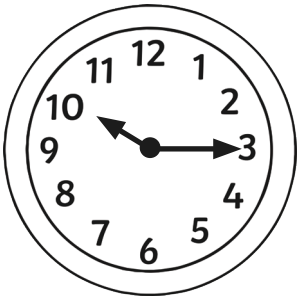

_____

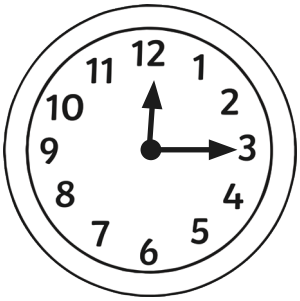

_____

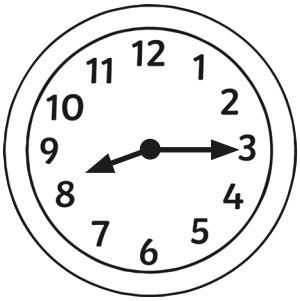

_____

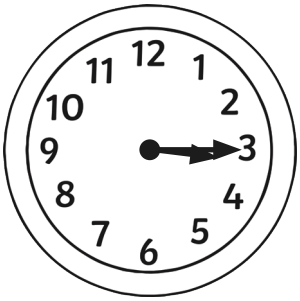

_____

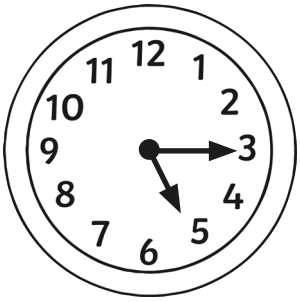

_____

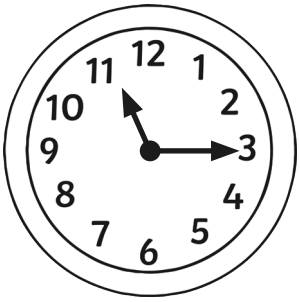

_____

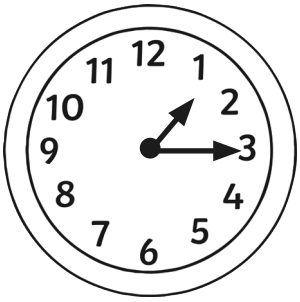

_____

Telling the Time

Write down the time each clock is showing on the line underneath.

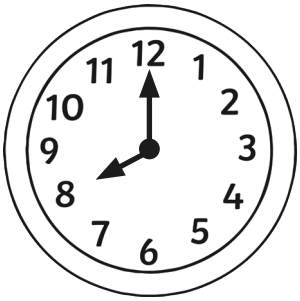

_____

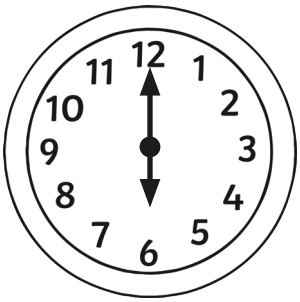

_____

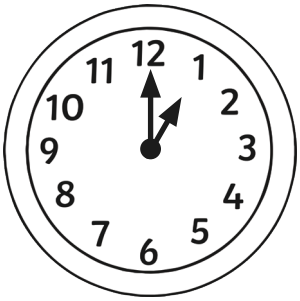

_____

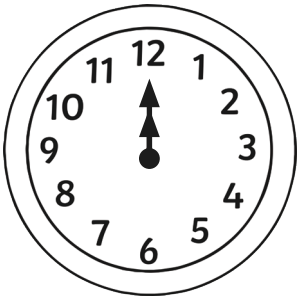

_____

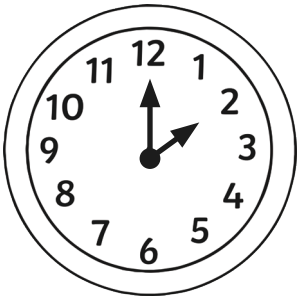

_____

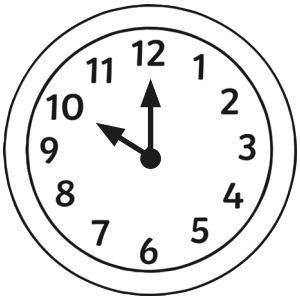

_____

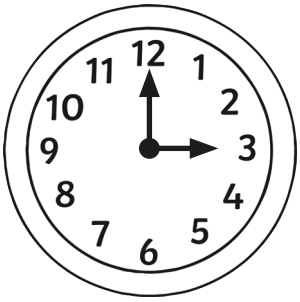

_____

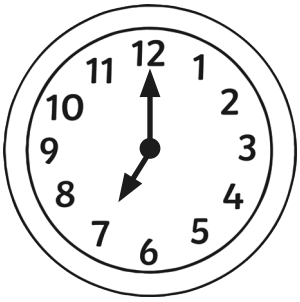

_____

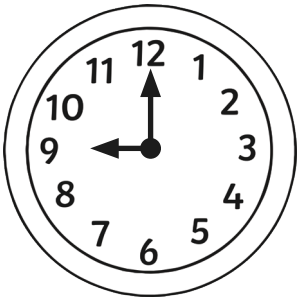

_____

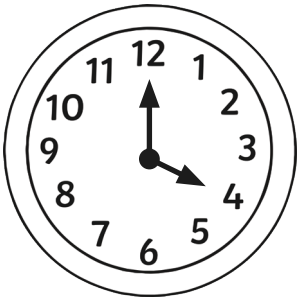

_____

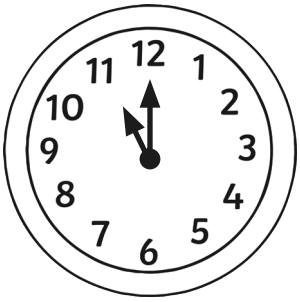

_____

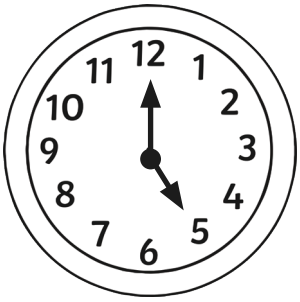

_____

Telling the Time

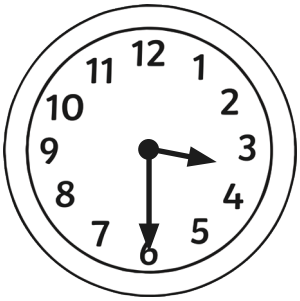

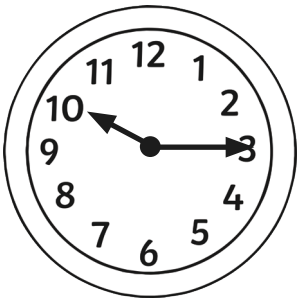

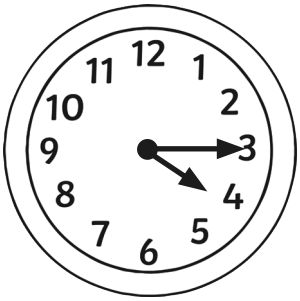

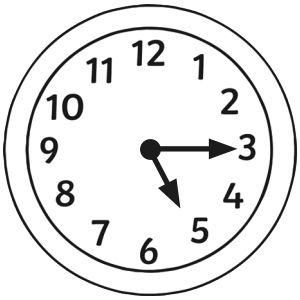

Write down the time each clock is showing on the line underneath.

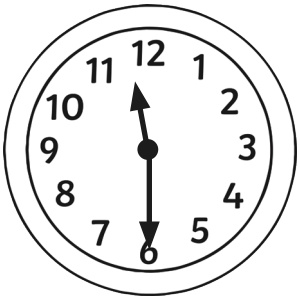

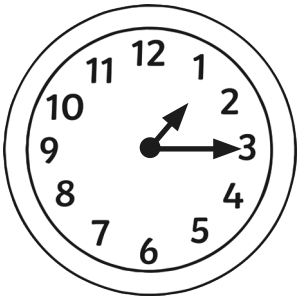

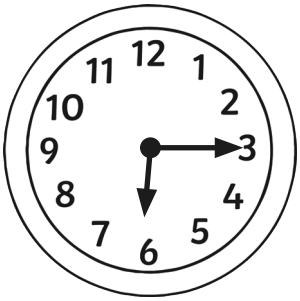

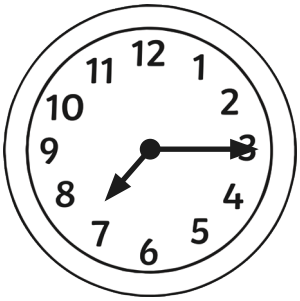

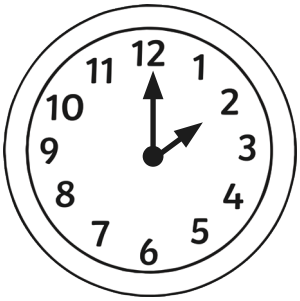

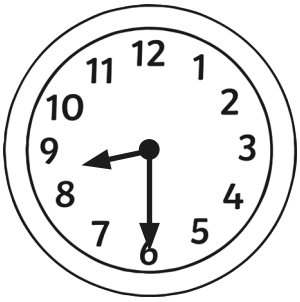

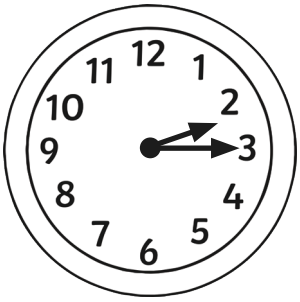

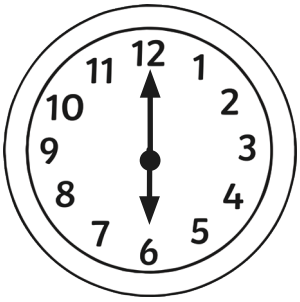

Telling the Time

Write down the time each clock is showing on the line underneath.

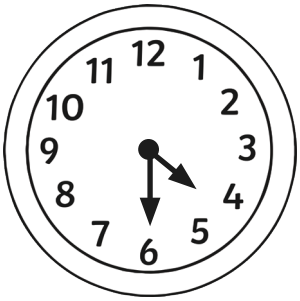

_____

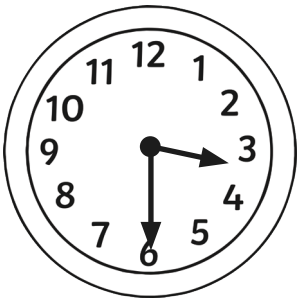

_____

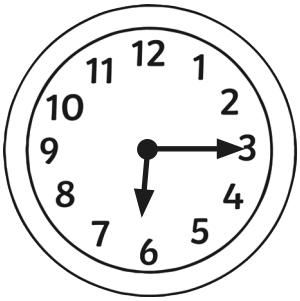

_____

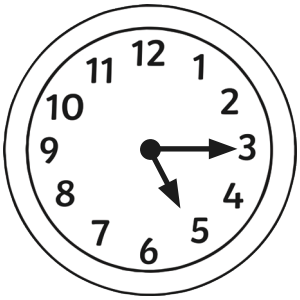

_____

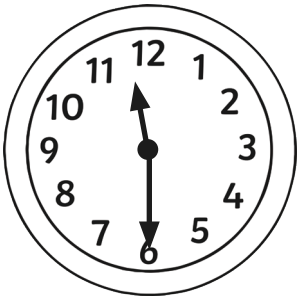

_____

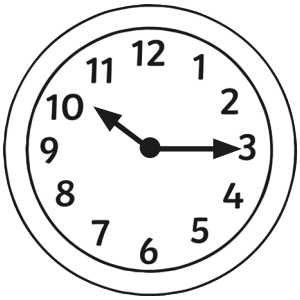

_____

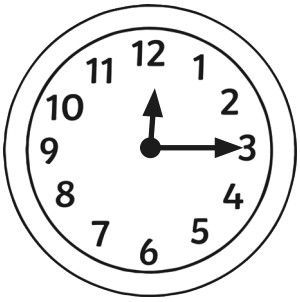

_____

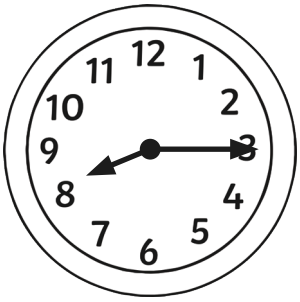

_____

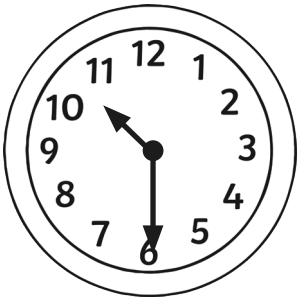

_____

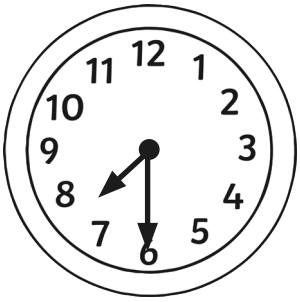

_____

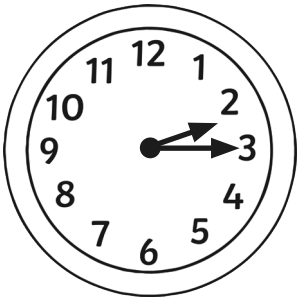

_____

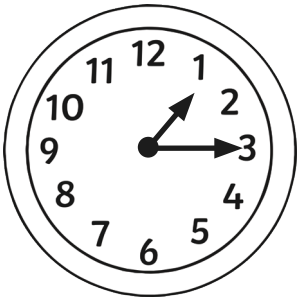

_____

Telling the Time **Answers**

Write down the time each clock is showing on the line underneath.

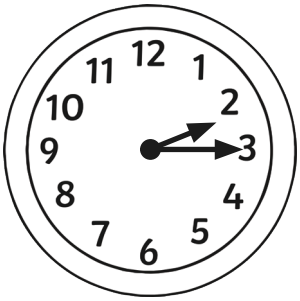 Quarter past 2	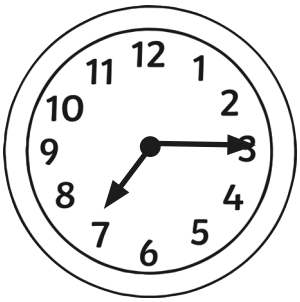 Quarter past 7	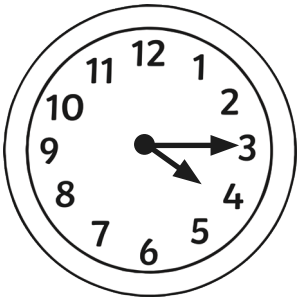 Quarter past 4
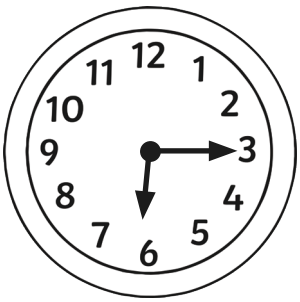 Quarter past 6	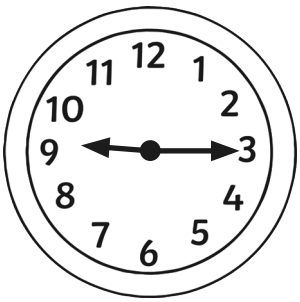 Quarter past 9	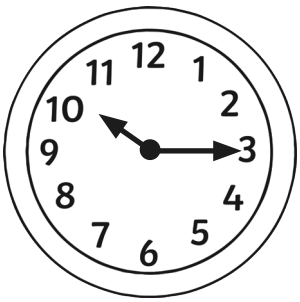 Quarter past 10
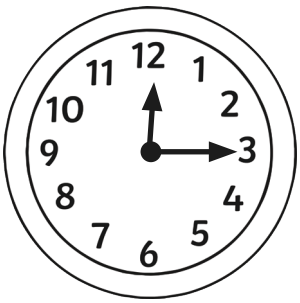 Quarter past 12	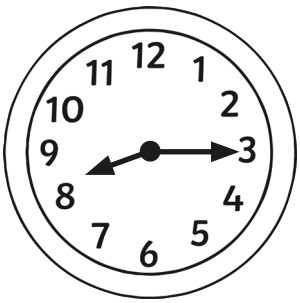 Quarter past 8	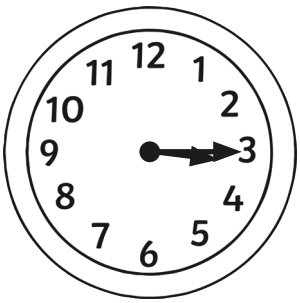 Quarter past 3
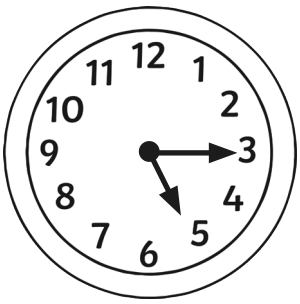 Quarter past 5	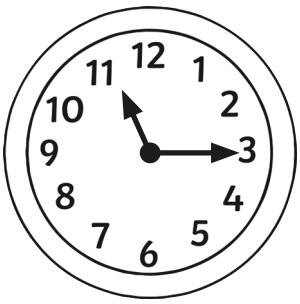 Quarter past 11	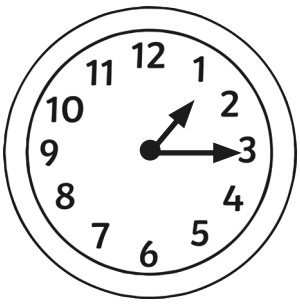 Quarter past 1

Telling the Time

Write down the time each clock is showing on the line underneath.

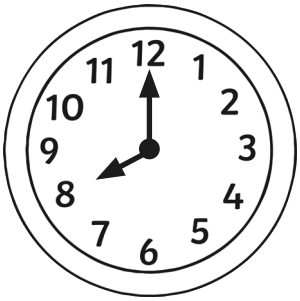 8 O'clock	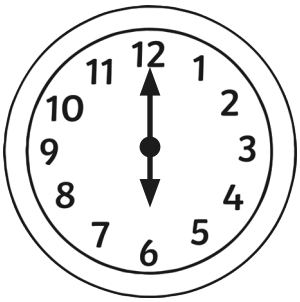 6 O'clock	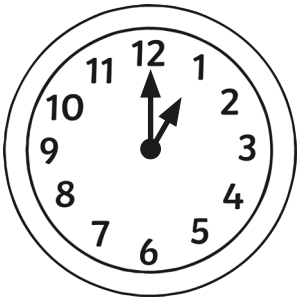 1 O'clock
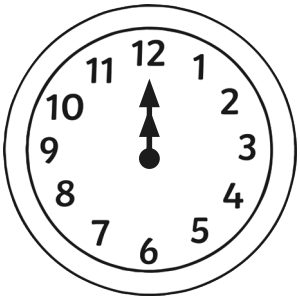 12 O'clock	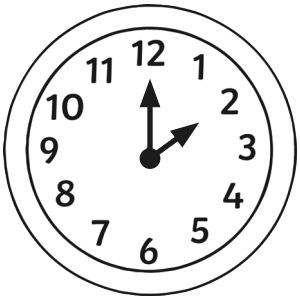 2 O'clock	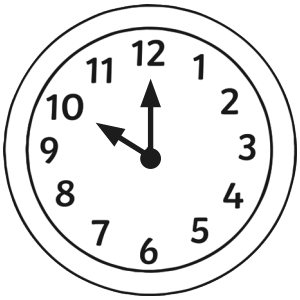 10 O'clock
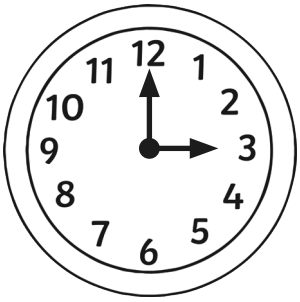 3 O'clock	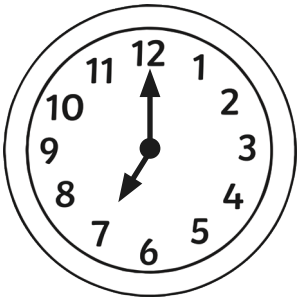 7 O'clock	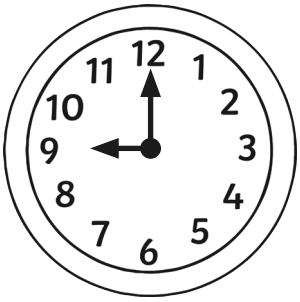 9 O'clock
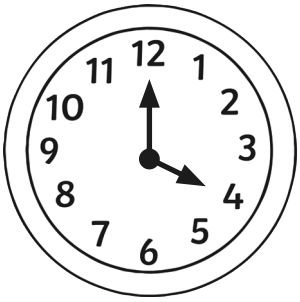 4 O'clock	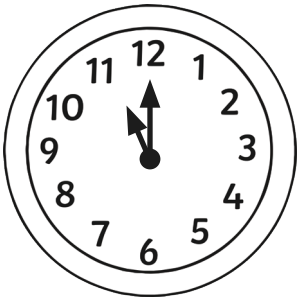 11 O'clock	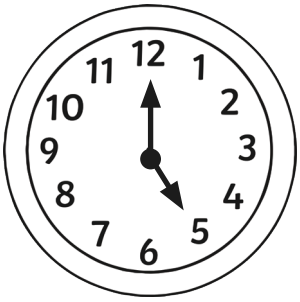 5 O'clock

Telling the Time **Answers**

Write down the time each clock is showing on the line underneath.

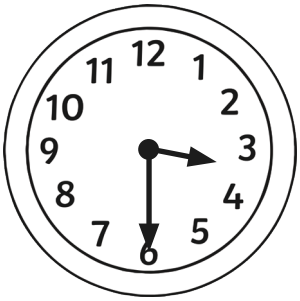 Half past 3	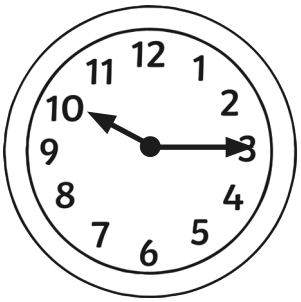 Quarter past 10	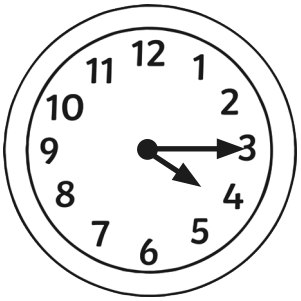 Quarter past 4
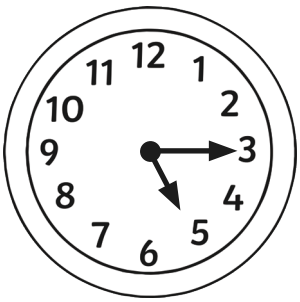 Quarter past 5	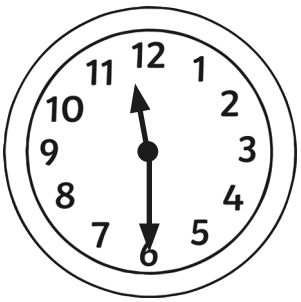 Half past 11	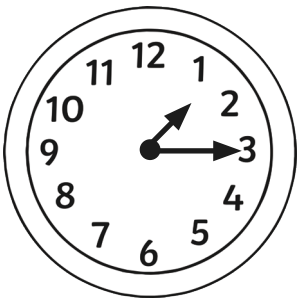 Quarter past 1
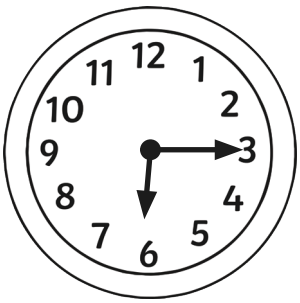 Quarter past 6	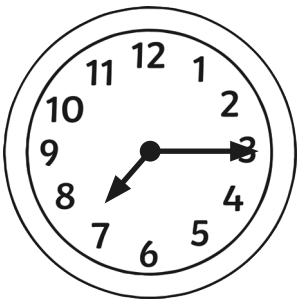 Quarter past 7	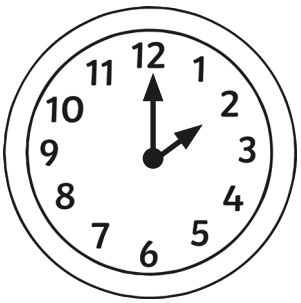 2 O'clock
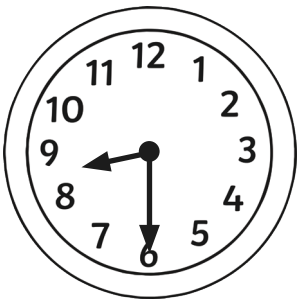 Half past 8	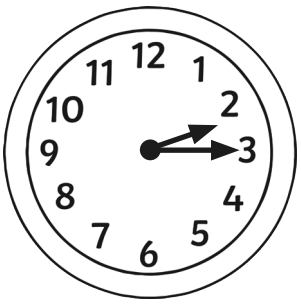 Quarter past 2	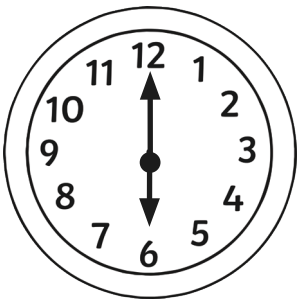 6 O'clock

Telling the Time **Answers**

Write down the time each clock is showing on the line underneath.

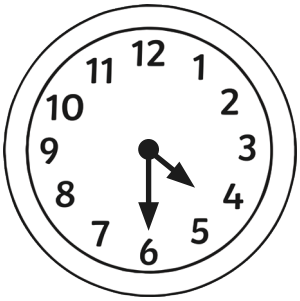 Half past 4	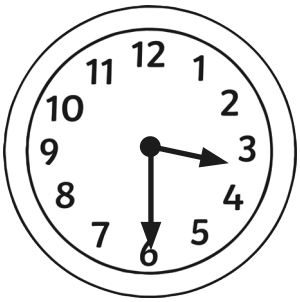 Half past 3	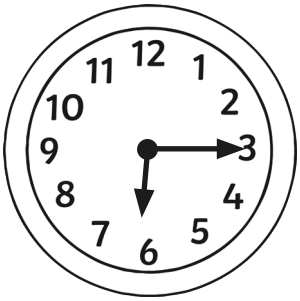 Quarter past 6
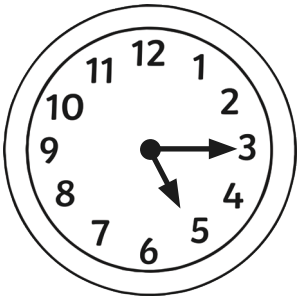 Quarter past 5	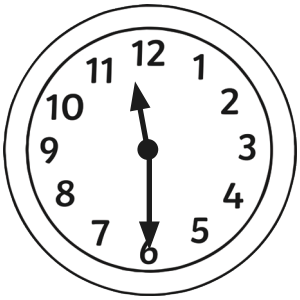 Half past 11	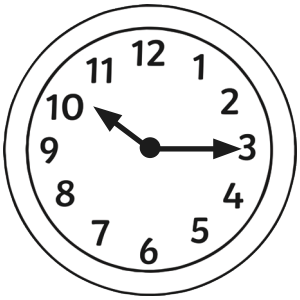 Quarter past 10
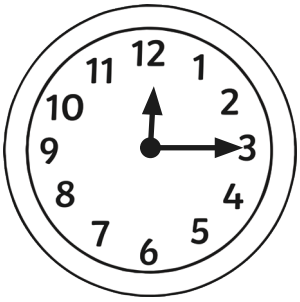 Quarter past 12	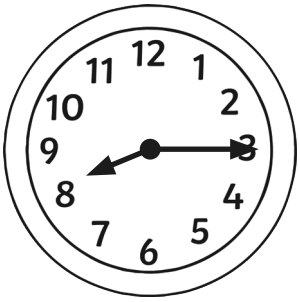 Quarter past 8	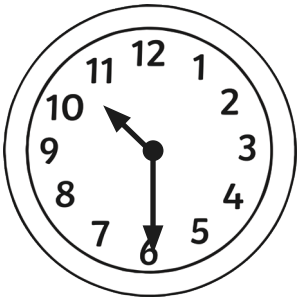 Half past 10
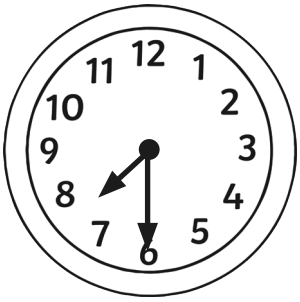 Half past 7	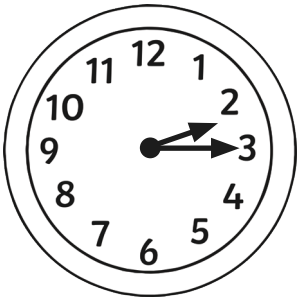 Quarter past 2	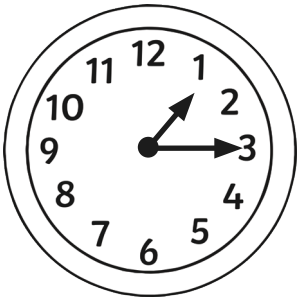 Quarter past 1